Name: KEY Pd: 1-6 Ast: B4

Moon Phases Diagram

Shade the appropriate side of each moon. In the boxes, draw what the moon will look like from Earth.

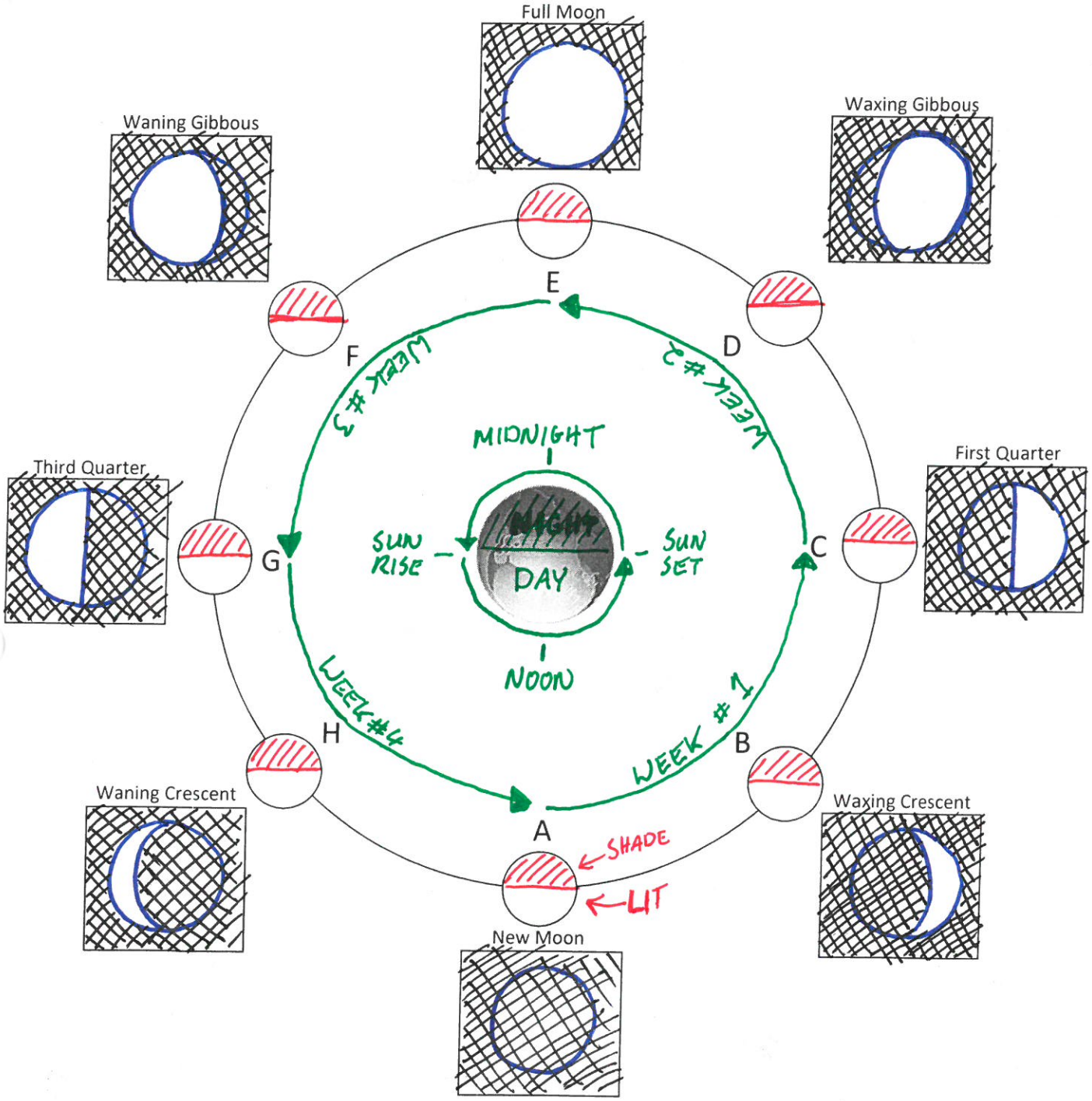

SUNLIGHT

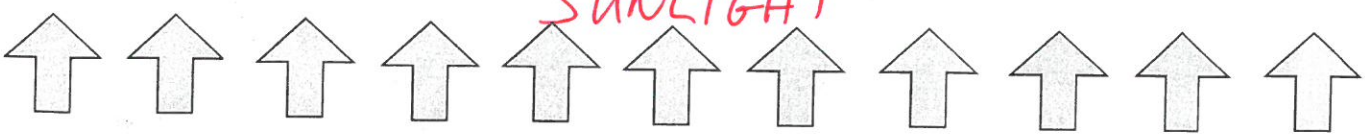

VIEW FROM THE TOP DOWN (FROM ABOVE)

Look at the picture of the Moon on the left. Apply what you learned about the positions of the Sun, Earth, and Moon and their effect on the Moon's phases to complete the diagram to the right. The arrows indicate the direction of the sunlight.

A. Shade in the appropriate side of the Earth.
B. Draw the Moon where it must be in order to appear as it does in the picture from Earth.
C. Shade in the appropriate side of the Moon.

1)

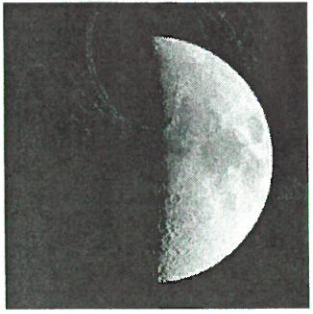

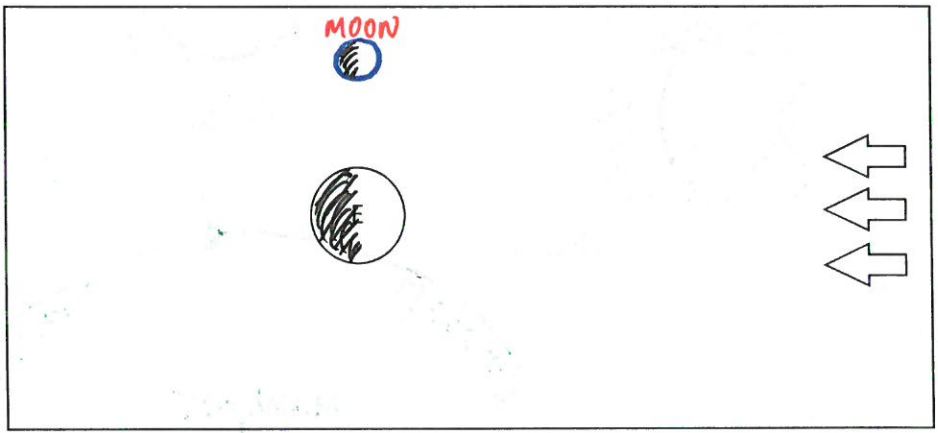

First Quarter

2)

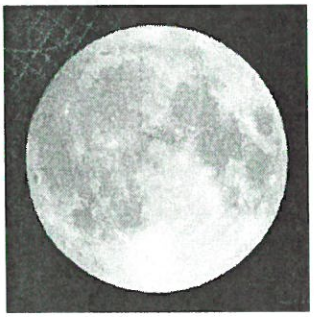

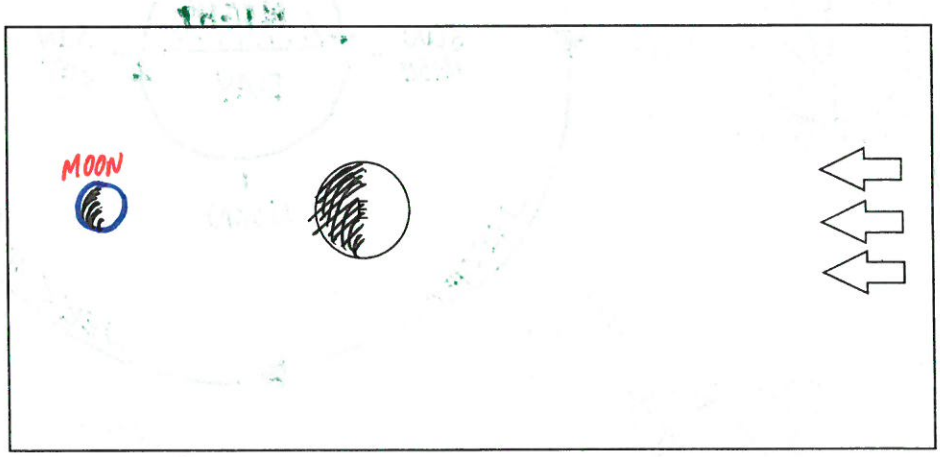

Full Moon

3)

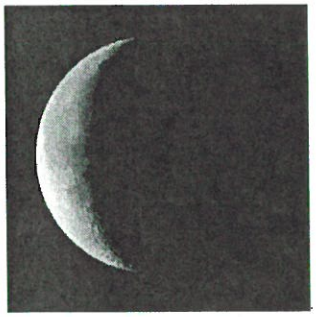

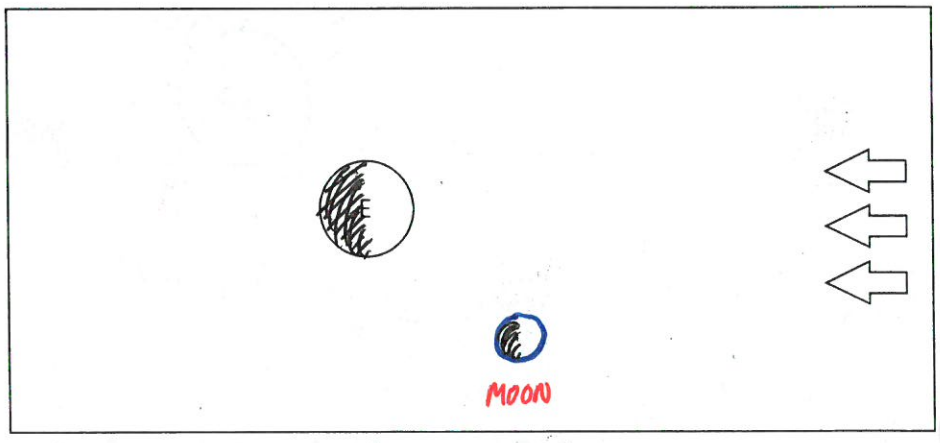

Waning Crescent